Scissor Lift

Science
- Area
- Behaviour of gases under pressure
- Forces

Design & Technology
- Assembling components
- Control of mechanisms
- Evaluating
- Using mechanisms – levers

Vocabulary
- Compression
- Cylinder
- Force
- Levers
- Manometer
- Pressure
- Pump
- Valve
- Weight

LEGO and the LEGO logo are trademarks of the/sont des marques de commerce de/son marcas registradas de LEGO Group. ©2008 The LEGO Group.

Connect

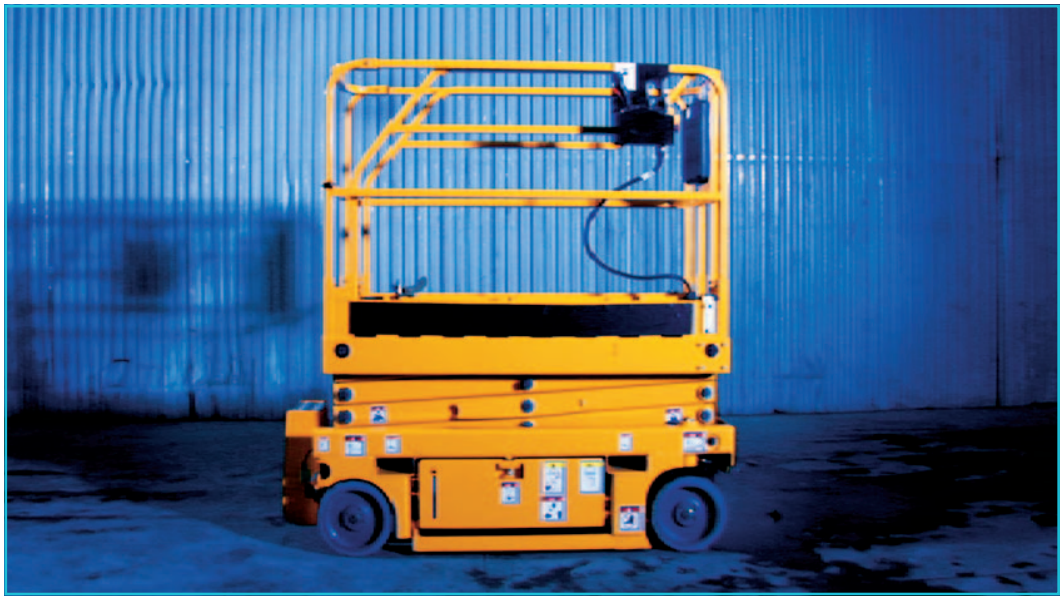

Scissor lifts are designed for easy and safe access to elevated positions and are often used where ladders are not an option. A scissor lift's work platform provides space for tools and movement, and can lift a heavy load.

Build the Scissor Lift and investigate how its function is influenced by weight and height. Let's find out!

LEGO and the LEGO logo are trademarks of the/sont des marques de commerce de/son marcas registradas de LEGO Group. ©2008 The LEGO Group.

Construct

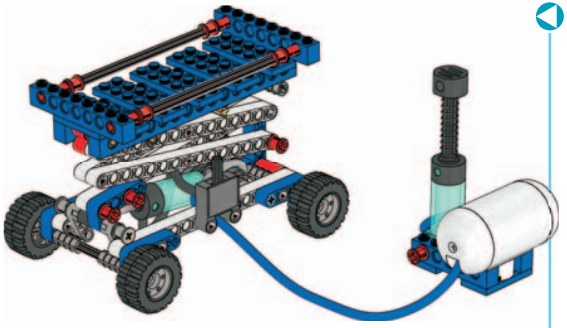

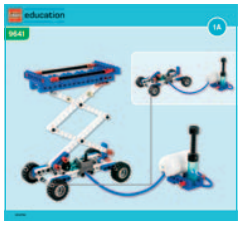

Build the Scissor Lift.
(All of book 1A and book 1B to page 11, step 15)

- Pump air into the system and make sure the Scissor Lift raises smoothly

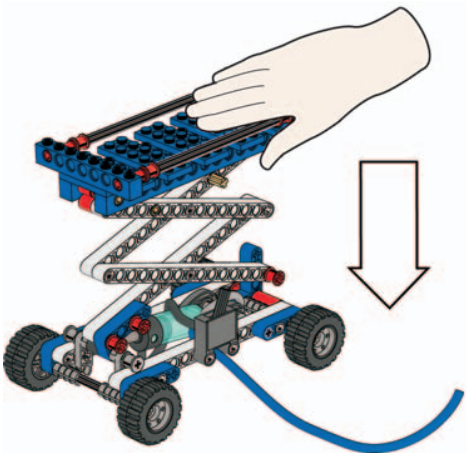

- Press down on the platform of the raised Scissor Lift

- When you let go, the platform should bounce back up again. If not, check for air leaks

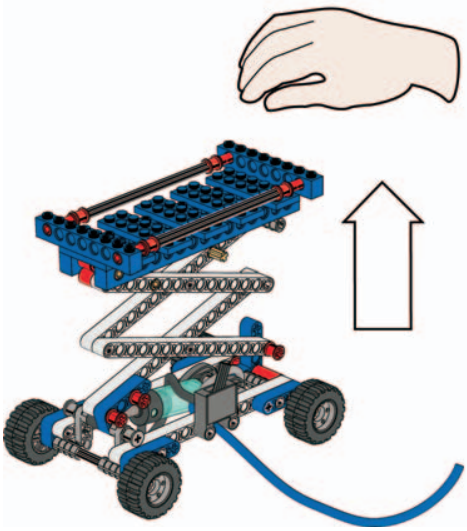

- Then lower the Scissor Lift and empty the air tank

Hint
The easiest way to empty the air tank is to disconnect the tube going from the air tank to the valve.

LEGO and the LEGO logo are trademarks of the/sont des marques de commerce de/son marcas registradas de LEGO Group. ©2008 The LEGO Group.

Contemplate

Going Up?

Find out what influence weight and height have on the number of pumps needed to raise the Scissor Lift to its maximum height.

First, predict how many pumps are needed to raise Scissor Lift A to its maximum height. *Record your predictions on the worksheet.*

Then, test how many pumps are needed. *Record your findings on the worksheet.*

A

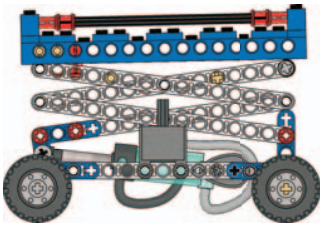

B

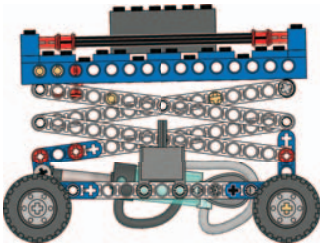

C

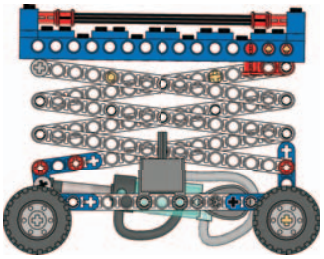

D

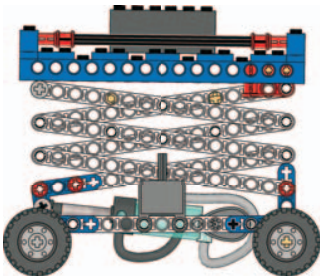

Have the students reflect on their investigations by asking questions such as:

- What did you predict would happen and why?
- How does the Scissor Lift work?
- How did you make sure the tests were fair?

LEGO and the LEGO logo are trademarks of the/sont des marques de commerce de/son marcas registradas de LEGO Group. ©2008 The LEGO Group.

Continue

How much pressure is needed?

You know how many pumps are needed to raise the Scissor Lift to its maximum height. Now add the manometer and find out how much pressure is needed (page 20, step 24).

First, predict how much pressure is needed to raise Scissor Lift A to its maximum height. *Record your prediction on the worksheet.*

Then, test how much pressure is needed. *Record your findings on the worksheet.*

Next, follow the same procedure for Scissor Lifts B, C and D.
Test several times to make sure your results are consistent.

A

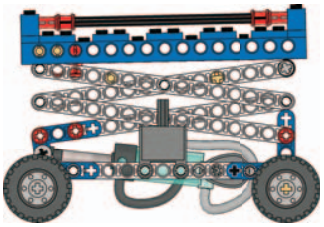

B

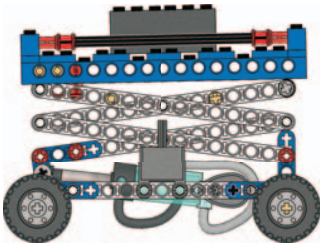

C

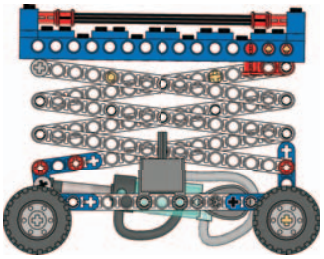

D

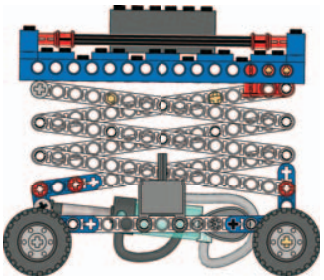

Optional: Further investigations

- Why does the pressure drop immediately after the Scissor Lift has reached its maximum height?

LEGO and the LEGO logo are trademarks of the/sont des marques de commerce de/son marcas registradas de LEGO Group. ©2008 The LEGO Group.